How Many Ways Can you Make .68¢ ?

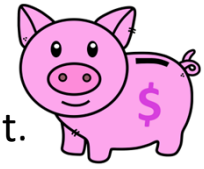

How many of each coin do you need to add up to the amount shown? Use the coins shown, do not use 0, each coin must be used. For the questions with the same coins, use a different way to show the amount.

❶ 25¢ _____ 1¢ _____ .68¢

❷ 25¢ _____ 5¢ _____ 1¢ _____ .68¢

❸ 10¢ _____ 5¢ _____ 1¢ _____ .68¢

❹ 25¢ _____ 10¢ _____ 1¢ _____ .68¢

❺ 50¢ _____ 10¢ _____ 1¢ _____ .68¢

❻ 10¢ _____ 1¢ _____ .68¢

❼ 5¢ _____ 1¢ _____ .68¢

©https://worksheetplace.com Clipart: Teachers Pay Teachers LiMish Creations